sQula® Leuk leren

Tel de dieren

Hoeveel dieren zie jij in totaal?
Trek een lijn naar het juiste getal.

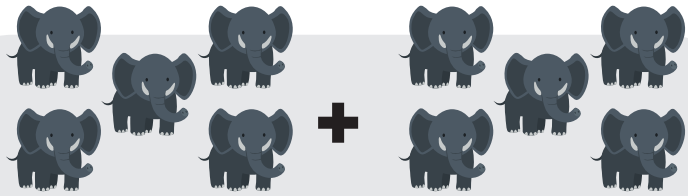

3

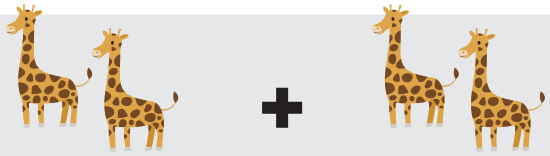

7

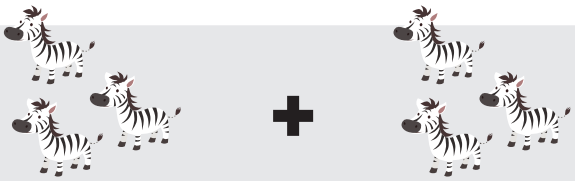

6

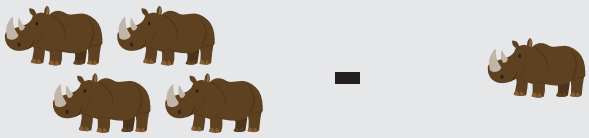

10

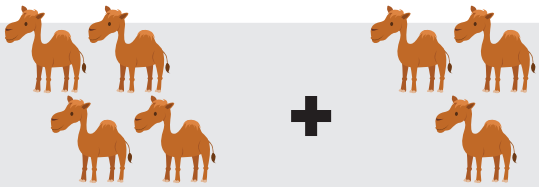

1

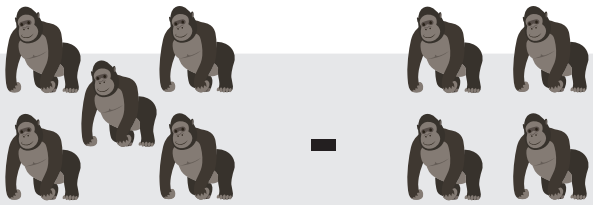

4

GROEP 3/4

Speel verder op leukleren.squla.nl